Continue to use the websites below to help with your counting in 2s, 5s and 10s:

https://www.youtube.com/watch?v=GvTcpfSnOMQ

https://www.youtube.com/watch?v=amxVL9KUmq8

https://www.youtube.com/watch?v=-gmEe0-_ex8

Year 1

Subtracting within 20

There are 16 biscuits on a plate. Mo eats 5 of them.

Complete the sentences.

First there were ___ biscuits.

Then ___ were eaten.

Now there are ___ biscuits.

16 – 5 = ___

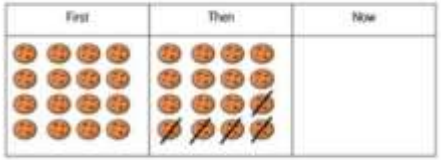

Fill in the missing numbers

Missing difference problem with number line:

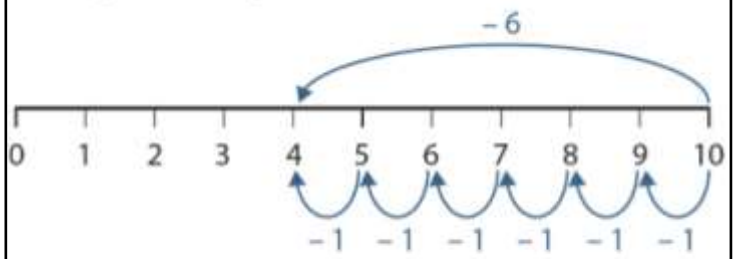

10 – 6 = ☐

Use a number line to fill in the missing numbers

10 – 4 = ☐

10 – 5 = ☐

10 – 6 = ☐

10 – 7 = ☐

15 - 4 =

11 - 4 =

20 - 8 =

18 - 6 =

19 - 4 =

Stem sentences

'First there were six children playing. Then five children went home. How many children are playing now?'

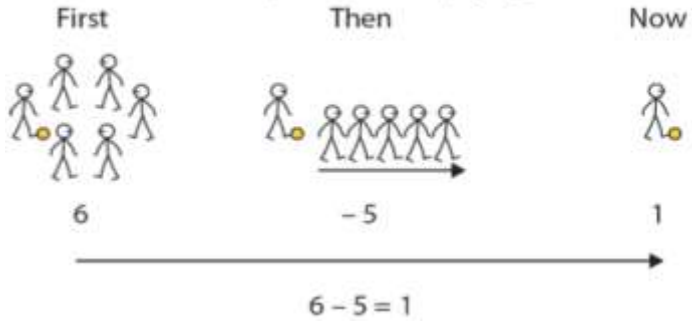

Say and write the stem sentence for the picture below.

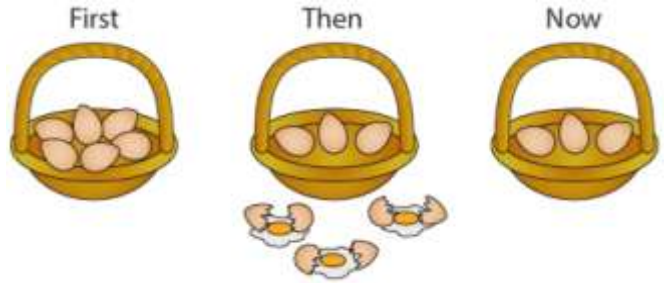

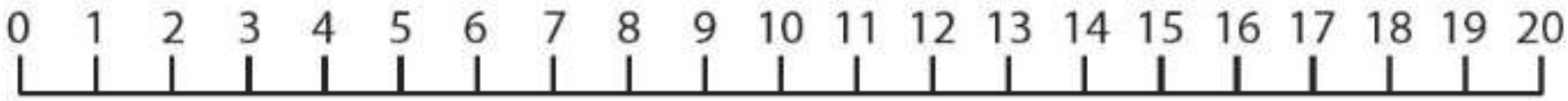
0 1 2 3 4 5 6 7 8 9 10 11 12 13 14 15 16 17 18 19 20